Name _____ Class _____ Date _____

Practice 10-2 Areas of Trapezoids, Rhombuses, and Kites

Find the area of each trapezoid.

1.

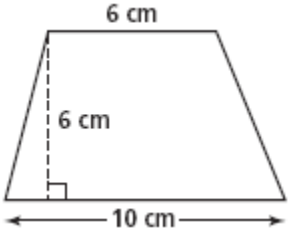

2.

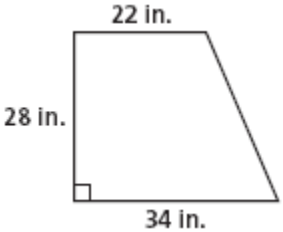

3.

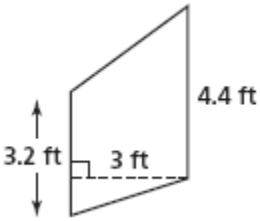

Find the area of each rhombus.

4.

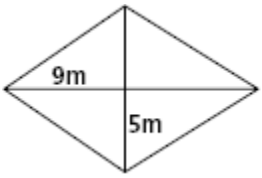

5.

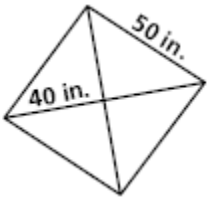

6.

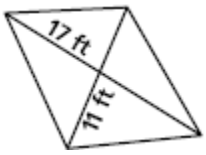

Find the area of each kite.

7.

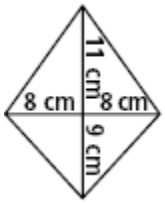

8.

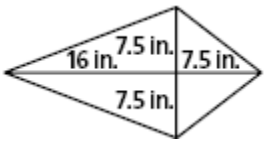

9.

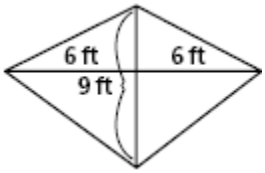

Find the area of each trapezoid. Leave your answers in simplest radical form.

10.

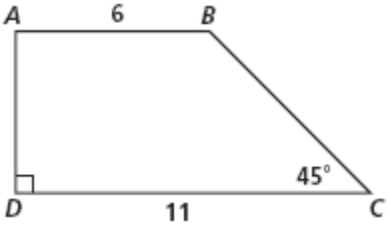

11.

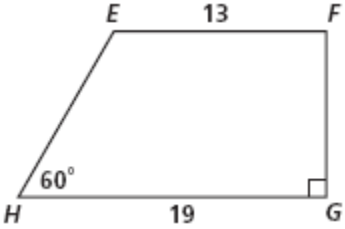

12.

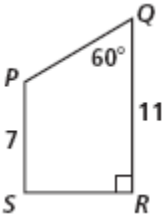

Find the area of each trapezoid to the nearest tenth.

13.

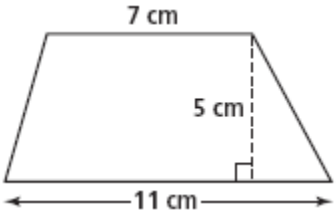

14.

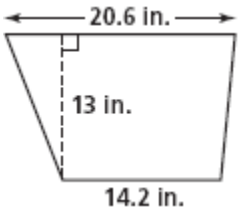

15.

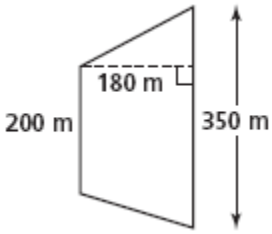